Cambridge Assessment International Education

Cambridge International AS & A Level

GEOGRAPHY **9696/12**

Paper 1 Core Physical Geography **May/June 2020**

INSERT **1 hour 30 minutes**

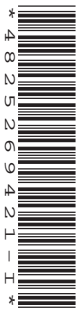

INFORMATION

- This insert contains all the resources referred to in the questions.
- You may annotate this insert and use the blank spaces for planning. **Do not write your answers** on the insert.

This document has **4** pages. Blank pages are indicated.

DC (CJ/FC) 186213/3
© UCLES 2020

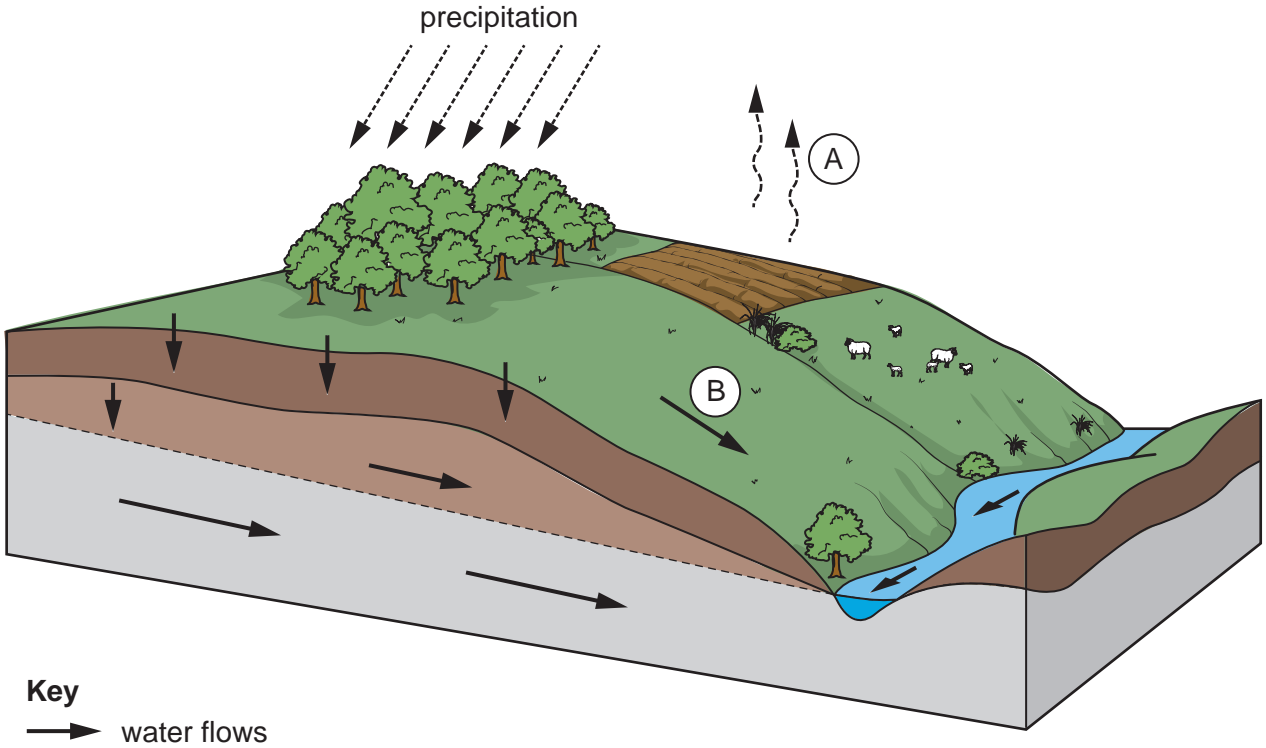

Fig. 1.1 for Question 1

Part of a drainage basin system

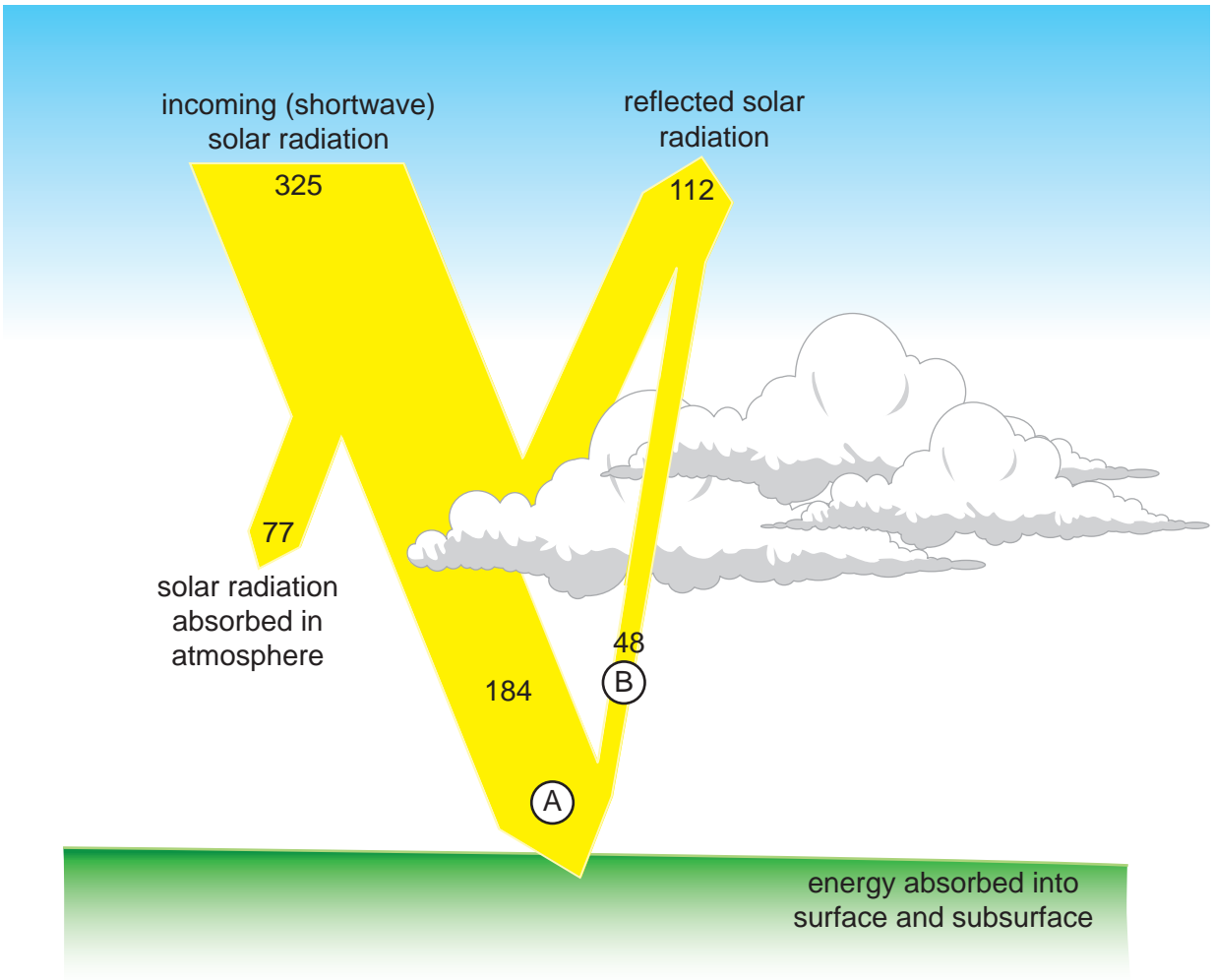

Fig. 2.1 for Question 2

A simplified diagram of one part of the energy budget over land

All units in W/m^2

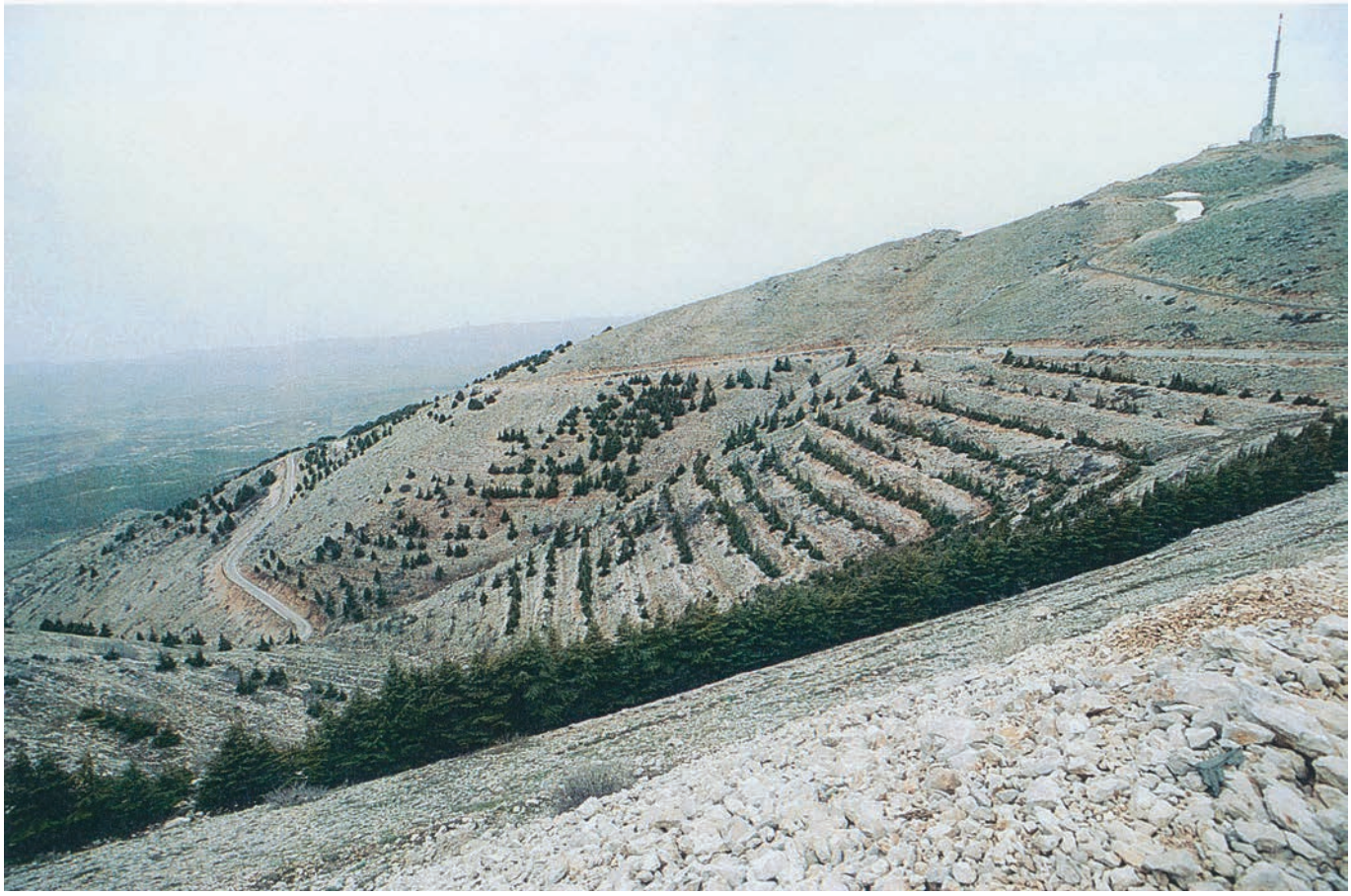

Fig. 3.1 for Question 3

A slope that has been modified to reduce mass movement

Permission to reproduce items where third-party owned material protected by copyright is included has been sought and cleared where possible. Every reasonable effort has been made by the publisher (UCLES) to trace copyright holders, but if any items requiring clearance have unwittingly been included, the publisher will be pleased to make amends at the earliest possible opportunity.

To avoid the issue of disclosure of answer-related information to candidates, all copyright acknowledgements are reproduced online in the Cambridge Assessment International Education Copyright Acknowledgements Booklet. This is produced for each series of examinations and is freely available to download at www.cambridgeinternational.org after the live examination series.

Cambridge Assessment International Education is part of the Cambridge Assessment Group. Cambridge Assessment is the brand name of the University of Cambridge Local Examinations Syndicate (UCLES), which itself is a department of the University of Cambridge.

© UCLES 2020